www.mymathscloud.com
My Maths Cloud

Please check the examination details below before entering your candidate information

Candidate surname	Other names

Pearson Edexcel International GCSE

Centre Number | Candidate Number

Thursday 5 November 2020

Morning (Time: 2 hours) | Paper Reference **4MA1/2H**

Mathematics A
Paper 2H
Higher Tier

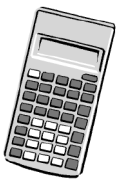

You must have: Ruler graduated in centimetres and millimetres, protractor, pair of compasses, pen, HB pencil, eraser, calculator. Tracing paper may be used.

Total Marks

Instructions

- Use **black** ink or ball-point pen.
- **Fill in the boxes** at the top of this page with your name, centre number and candidate number.
- Answer **all** questions.
- Without sufficient working, correct answers may be awarded no marks.
- Answer the questions in the spaces provided – *there may be more space than you need.*
- **Calculators may be used.**
- You must **NOT** write anything on the formulae page. Anything you write on the formulae page will gain NO credit.

Information

- The total mark for this paper is 100.
- The marks for **each** question are shown in brackets – *use this as a guide as to how much time to spend on each question.*

Advice

- Read each question carefully before you start to answer it.
- Check your answers if you have time at the end.

Turn over ▶

©2020 Pearson Education Ltd.
1/1/1/1/

P 6 2 6 5 7 A 0 1 2 4

Pearson

www.mymathscloud.com
My Maths Cloud

International GCSE Mathematics

Formulae sheet – Higher Tier

Arithmetic series

Sum to n terms, $S_n = \frac{n}{2}[2a + (n-1)d]$

The quadratic equation

The solutions of $ax^2 + bx + c = 0$ where $a \neq 0$ are given by:

$$x = \frac{-b \pm \sqrt{b^2 - 4ac}}{2a}$$

Area of trapezium $= \frac{1}{2}(a+b)h$

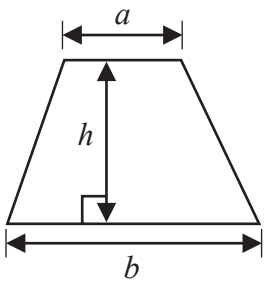

Trigonometry

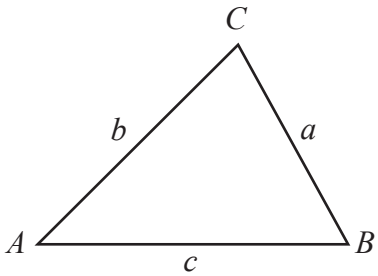

In any triangle *ABC*

Sine Rule $\frac{a}{\sin A} = \frac{b}{\sin B} = \frac{c}{\sin C}$

Cosine Rule $a^2 = b^2 + c^2 - 2bc\cos A$

Area of triangle $= \frac{1}{2}ab\sin C$

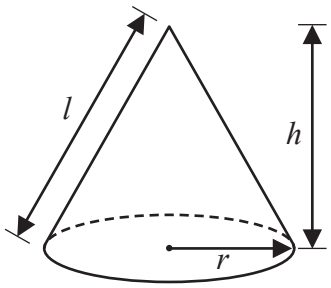

Volume of cone $= \frac{1}{3}\pi r^2 h$

Curved surface area of cone $= \pi r l$

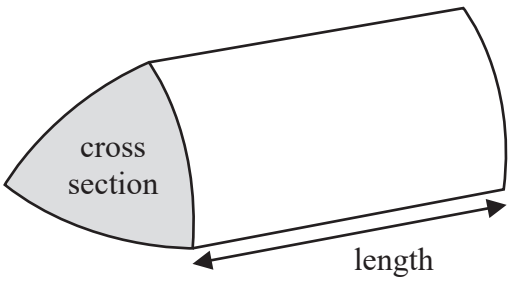

Volume of prism
= area of cross section × length

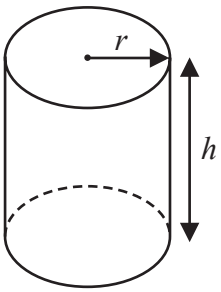

Volume of cylinder $= \pi r^2 h$
Curved surface area of cylinder $= 2\pi r h$

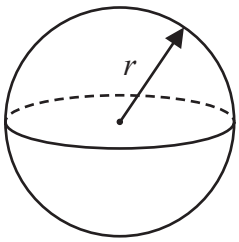

Volume of sphere $= \frac{4}{3}\pi r^3$

Surface area of sphere $= 4\pi r^2$

DO NOT WRITE IN THIS AREA
DO NOT WRITE IN THIS AREA
DO NOT WRITE IN THIS AREA

P 6 2 6 5 7 A 0 2 2 4

www.mymathscloud.com
My Maths Cloud

DO NOT WRITE IN THIS AREA
DO NOT WRITE IN THIS AREA
DO NOT WRITE IN THIS AREA

Answer ALL TWENTY ONE questions.

Write your answers in the spaces provided.

You must write down all the stages in your working.

1 (a) Simplify $g^6 \times g^4$

.....

(1)

(b) Simplify $k^{10} \div k^3$

.....

(1)

(c) Simplify $(3cd^4)^2$

.....

(2)

(d) Solve the inequality $4x + 7 > 2$

.....

(2)

(Total for Question 1 is 6 marks)

www.mymathscloud.com
My Maths Cloud

2 The table shows information about the lengths of time, in minutes, 120 customers spent in a supermarket.

Length of time (L minutes)	**Frequency**
$20 < L \leqslant 30$	6
$30 < L \leqslant 40$	26
$40 < L \leqslant 50$	31
$50 < L \leqslant 60$	40
$60 < L \leqslant 70$	17

(a) Write down the modal class.

.....

(1)

(b) Work out an estimate for the mean length of time spent by the 120 customers in the supermarket.

.....minutes

(4)

(Total for Question 2 is 5 marks)

DO NOT WRITE IN THIS AREA
DO NOT WRITE IN THIS AREA
DO NOT WRITE IN THIS AREA

www.mymathscloud.com
My Maths Cloud

DO NOT WRITE IN THIS AREA
DO NOT WRITE IN THIS AREA
DO NOT WRITE IN THIS AREA

3

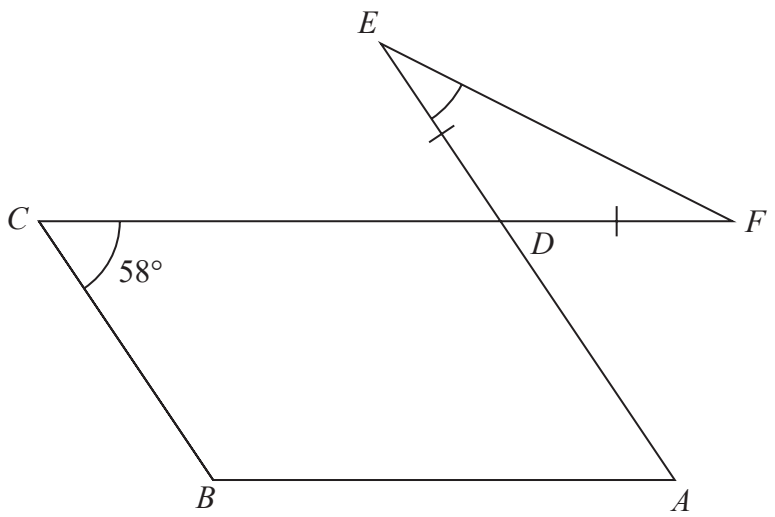

Diagram **NOT** accurately drawn

The diagram shows a parallelogram *ABCD* and an isosceles triangle *DEF* in which *DE* = *DF*

CDF and *ADE* are straight lines.
Angle *BCD* = 58°

Work out the size of angle *DEF*.
Give a reason for each stage of your working.

.....°

(Total for Question 3 is 5 marks)

4 Andreas, Isla and Paulo share some money in the ratios 3 : 2 : 5

The **total** amount of money that Isla and Paulo receive is £76 more than the amount of money that Andreas receives.

Andreas buys a video game for £48.50 with some of his share of the money.

Work out how much money Andreas has left from his share of the money when he has bought the video game.

£.....

(Total for Question 4 is 4 marks)

www.mymathscloud.com
My Maths Cloud
DO NOT WRITE IN THIS AREA
DO NOT WRITE IN THIS AREA
DO NOT WRITE IN THIS AREA

www.mymathscloud.com
My Maths Cloud

DO NOT WRITE IN THIS AREA
DO NOT WRITE IN THIS AREA
DO NOT WRITE IN THIS AREA

5 Himari's annual salary is 3 130 000 Japanese Yen (JPY).
She gets a salary increase of 4%

(a) Work out Himari's salary after this increase.

.....JPY
(3)

Kaito bought a car.
The value of the car when Kaito bought it was 750 000 JPY.
At the end of each year, the value of his car had depreciated by 15%

(b) Work out the value of Kaito's car at the end of 3 years.
Give your answer correct to the nearest JPY.

..... JPY
(3)

(Total for Question 5 is 6 marks)

6

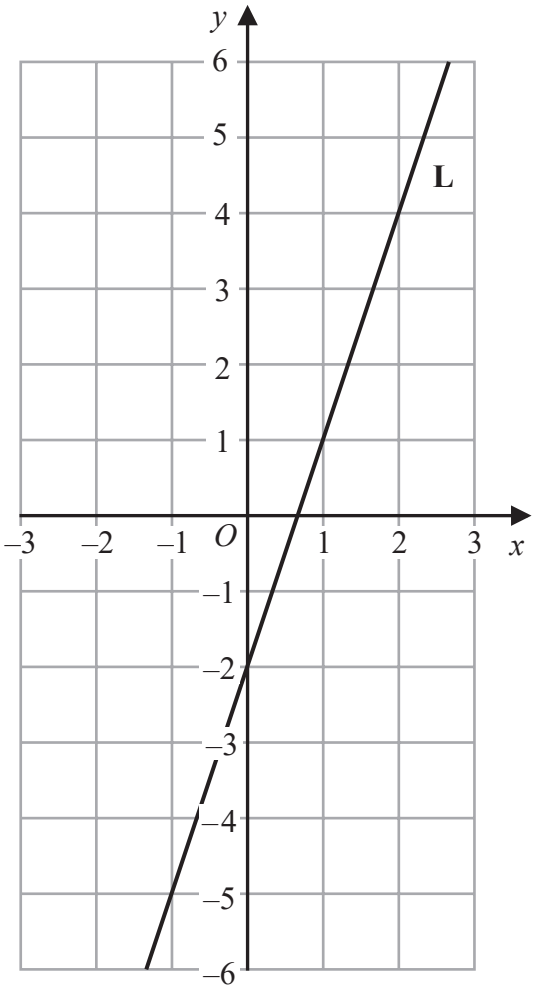

The line **L** is shown on the grid.

Find an equation for **L**.

.....

(Total for Question 6 is 2 marks)

www.mymathscloud.com
My Maths Cloud
DO NOT WRITE IN THIS AREA
DO NOT WRITE IN THIS AREA
DO NOT WRITE IN THIS AREA

www.mymathscloud.com
My Maths Cloud

DO NOT WRITE IN THIS AREA
DO NOT WRITE IN THIS AREA
DO NOT WRITE IN THIS AREA

7

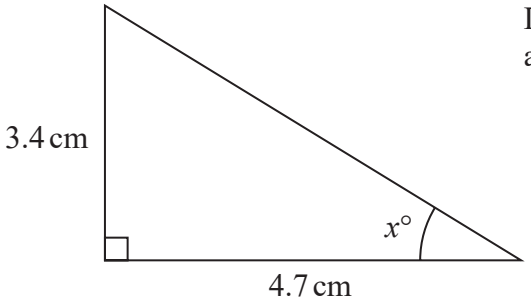

Diagram **NOT** accurately drawn

The diagram shows a right-angled triangle.

Calculate the value of x.
Give your answer correct to one decimal place.

x = ...

(Total for Question 7 is 3 marks)

8

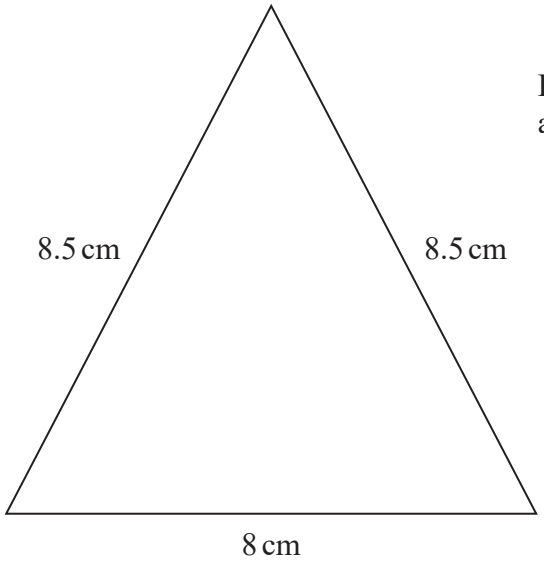

Diagram **NOT** accurately drawn

The diagram shows an isosceles triangle.

Work out the area of the triangle.

.....cm^2

(Total for Question 8 is 4 marks)

www.mymathscloud.com
My Maths Cloud
DO NOT WRITE IN THIS AREA
DO NOT WRITE IN THIS AREA
DO NOT WRITE IN THIS AREA

www.mymathscloud.com
My Maths Cloud

DO NOT WRITE IN THIS AREA
DO NOT WRITE IN THIS AREA
DO NOT WRITE IN THIS AREA

9

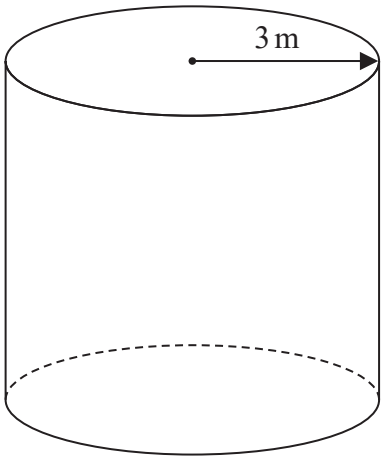

Diagram **NOT** accurately drawn

The diagram shows a solid cylinder with radius 3 m.

The volume of the cylinder is 72π m^3

Calculate the **total** surface area of the cylinder.
Give your answer correct to 3 significant figures.

.....m^2

(Total for Question 9 is 5 marks)

www.mymathscloud.com
My Maths Cloud

10 The table shows information about the number of minutes each of 120 buses was late last Monday.

Number of minutes late (L)	Frequency
$0 < L \leqslant 10$	10
$10 < L \leqslant 20$	16
$20 < L \leqslant 30$	44
$30 < L \leqslant 40$	29
$40 < L \leqslant 50$	15
$50 < L \leqslant 60$	6

(a) Complete the cumulative frequency table below.

Number of minutes late (L)	Cumulative frequency
$0 < L \leqslant 10$	
$0 < L \leqslant 20$	
$0 < L \leqslant 30$	
$0 < L \leqslant 40$	
$0 < L \leqslant 50$	
$0 < L \leqslant 60$	

(1)

DO NOT WRITE IN THIS AREA
DO NOT WRITE IN THIS AREA
DO NOT WRITE IN THIS AREA

www.mymathscloud.com
My Maths Cloud

DO NOT WRITE IN THIS AREA
DO NOT WRITE IN THIS AREA
DO NOT WRITE IN THIS AREA

(b)

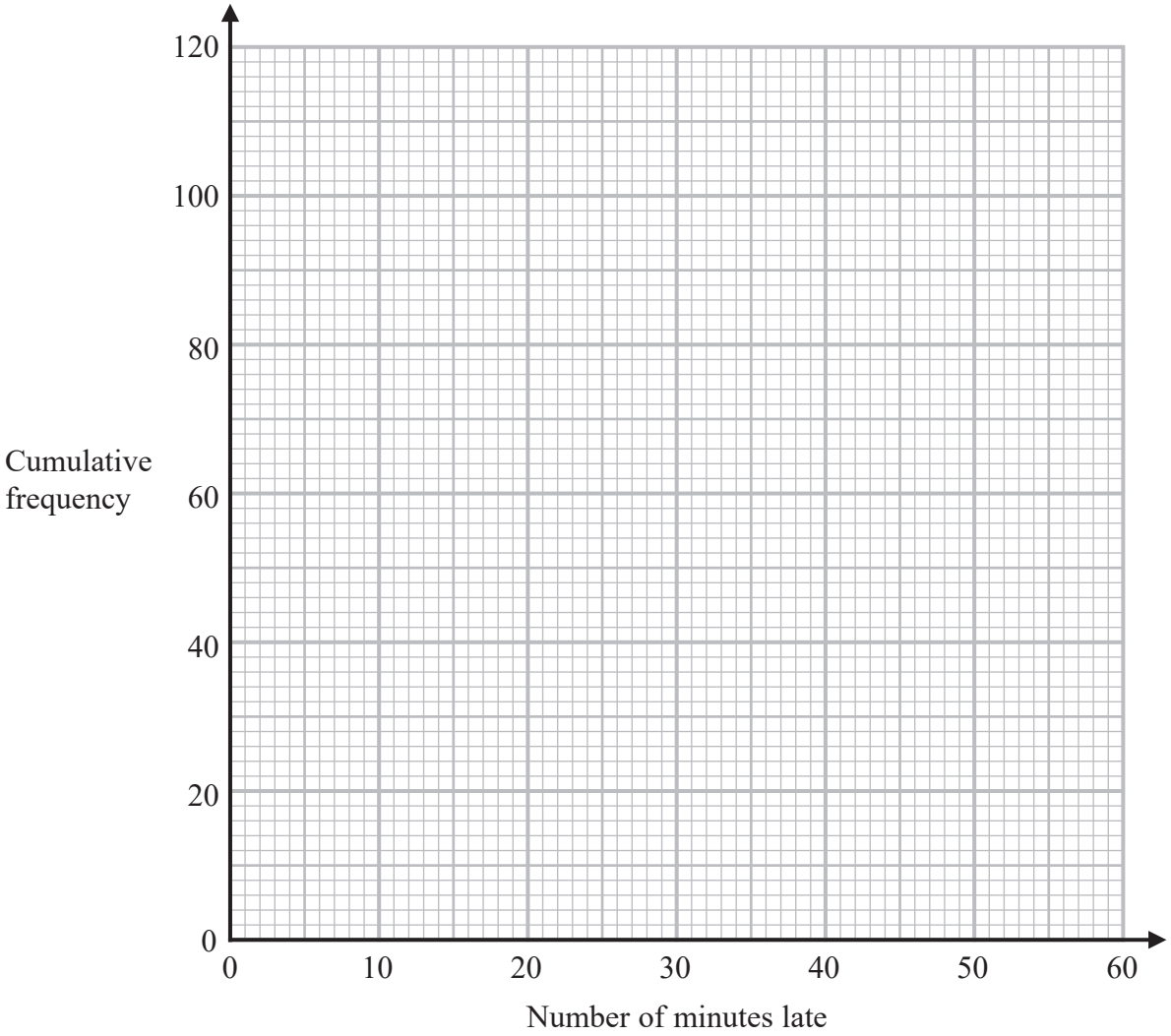

On the grid, draw a cumulative frequency graph for your table.

(2)

(c) Use your graph to find an estimate for the interquartile range.

.....minutes

(2)

(d) Use your graph to find an estimate for the number of buses that were more than 48 minutes late last Monday.

.....

(2)

(Total for Question 10 is 7 marks)

www.mymathscloud.com
My Maths Cloud

11 (a) Simplify fully $(8e^{15})^{\frac{2}{3}}$

.....

(2)

(b) Express $\left(\frac{y}{2}\right)^{-4}$ in the form ay^n where a and n are integers.

.....

(2)

(c) Solve $\frac{4x-2}{3} - \frac{5-3x}{4} = 6$

Show clear algebraic working.

$x =$ .....

(4)

(Total for Question 11 is 8 marks)

DO NOT WRITE IN THIS AREA
DO NOT WRITE IN THIS AREA
DO NOT WRITE IN THIS AREA

DO NOT WRITE IN THIS AREA
DO NOT WRITE IN THIS AREA
DO NOT WRITE IN THIS AREA

www.mymathscloud.com
My Maths Cloud

12 Given that $\dfrac{3^x}{9^{3x}} = 81$

find the value of x.
Show clear algebraic working.

$x =$ .....

(Total for Question 12 is 3 marks)

13 Use algebra to show that $0.6\dot{8}\dot{1} = \dfrac{15}{22}$

(Total for Question 13 is 2 marks)

www.mymathscloud.com
My Maths Cloud

14 $\mathscr{E} = \{\text{integers } x \text{ such that } 10 \leqslant x \leqslant 25\}$
$A = \{x : x < 18\}$
$B = \{x : 13 \leqslant x < 22\}$

(a) Write down n(A)

.....
(1)

(b) List the members of the set $(A \cup B)'$

.....
(2)

(c) List the members of the set $A' \cap B$

.....
(2)

$C \subset A$, $C \subset B$ and n(C) = 5

(d) List the members of the set C

.....
(1)

(Total for Question 14 is 6 marks)

DO NOT WRITE IN THIS AREA
DO NOT WRITE IN THIS AREA
DO NOT WRITE IN THIS AREA

DO NOT WRITE IN THIS AREA
DO NOT WRITE IN THIS AREA
DO NOT WRITE IN THIS AREA

www.mymathscloud.com
My Maths Cloud

15 Make x the subject of $y = \dfrac{5 - 2x}{x + 3}$

.....

(Total for Question 15 is 4 marks)

16 Solve the simultaneous equations

$$3xy - y^2 = 8$$
$$x - 2y = 1$$

Show clear algebraic working.

.....

(Total for Question 16 is 5 marks)

www.mymathscloud.com
My Maths Cloud
DO NOT WRITE IN THIS AREA
DO NOT WRITE IN THIS AREA
DO NOT WRITE IN THIS AREA

www.mymathscloud.com
My Maths Cloud

DO NOT WRITE IN THIS AREA
DO NOT WRITE IN THIS AREA
DO NOT WRITE IN THIS AREA

17

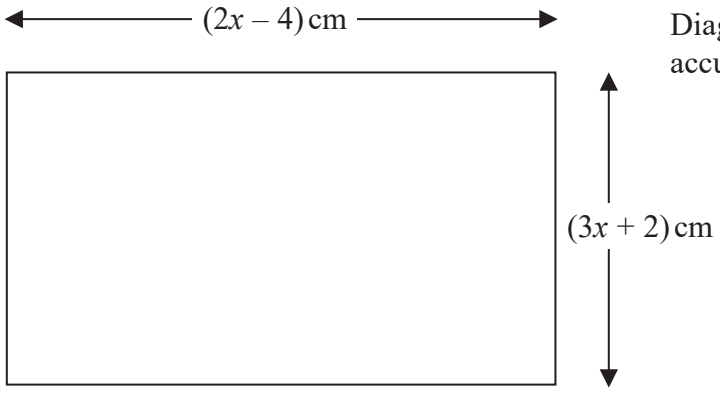

Diagram **NOT** accurately drawn

The diagram shows a rectangle.

The area of the rectangle is A cm^2

Given that $A < 3x + 27$
find the range of possible values for x.

.....

(Total for Question 17 is 5 marks)

18

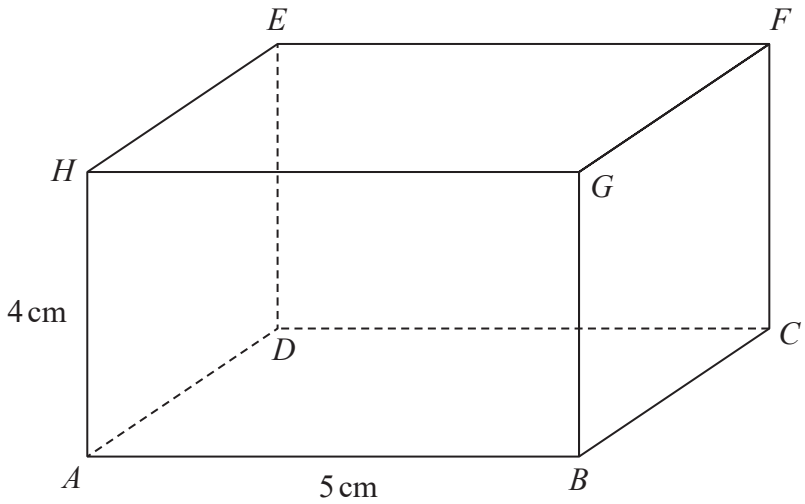

Diagram **NOT** accurately drawn

The diagram shows cuboid *ABCDEFGH*.

$AB = 5$ cm
$AH = 4$ cm
The size of the angle between CH and the plane $ABCD$ is 35°

Calculate the volume of the cuboid.
Give your answer correct to 3 significant figures.

.....cm^3

(Total for Question 18 is 5 marks)

www.mymathscloud.com
My Maths Cloud
DO NOT WRITE IN THIS AREA
DO NOT WRITE IN THIS AREA
DO NOT WRITE IN THIS AREA

www.mymathscloud.com
My Maths Cloud

DO NOT WRITE IN THIS AREA
DO NOT WRITE IN THIS AREA
DO NOT WRITE IN THIS AREA

19 OAB is a triangle.

$\overrightarrow{OA} = \mathbf{a}$ $\quad$ $\overrightarrow{OB} = \mathbf{b}$

The point C lies on OA such that $OC : CA = 1 : 2$
The point D lies on OB such that $OD : DB = 1 : 2$

Using a vector method, prove that $ABDC$ is a trapezium.

(Total for Question 19 is 3 marks)

www.mymathscloud.com
My Maths Cloud

20 A bag contains X counters.

There are only red counters and blue counters in the bag.

There are 4 more blue counters than red counters in the bag.

Finty takes at random 2 counters from the bag.

The probability that Finty takes 2 blue counters from the bag is $\frac{3}{8}$

Work out the value of X.
Show clear algebraic working.

.....

(Total for Question 20 is 5 marks)

DO NOT WRITE IN THIS AREA
DO NOT WRITE IN THIS AREA
DO NOT WRITE IN THIS AREA

www.mymathscloud.com
My Maths Cloud

DO NOT WRITE IN THIS AREA
DO NOT WRITE IN THIS AREA
DO NOT WRITE IN THIS AREA

21 The function f is such that $f(x) = 5 + 6x - x^2 \quad \text{for } x \leqslant 3$

(a) Express $5 + 6x - x^2$ in the form $p - (x - q)^2$ where p and q are constants.

.....

(2)

(b) Using your answer to part (a), find the range of values of x for which $f^{-1}(x)$ is positive.

.....

(5)

(Total for Question 21 is 7 marks)

TOTAL FOR PAPER IS 100 MARKS

www.mymathscloud.com
My Maths Cloud

DO NOT WRITE IN THIS AREA
DO NOT WRITE IN THIS AREA
DO NOT WRITE IN THIS AREA

BLANK PAGE